Name: ..... Class: .....

Lines, line segments and rays

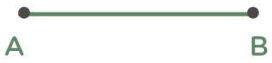

What is the name of this figure?

.....

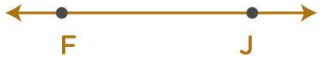

What is the name of this figure?

.....

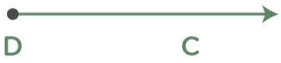

What is the name of this figure?

.....

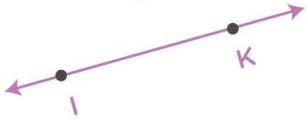

What is the name of this figure?

.....

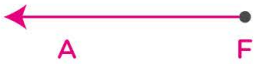

What is the name of this figure?

.....

Identify which of the figures below is a line, ray or line segment (A,B).

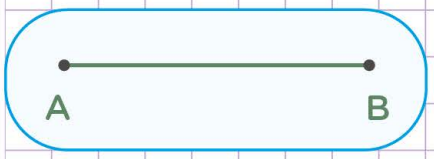

is .....

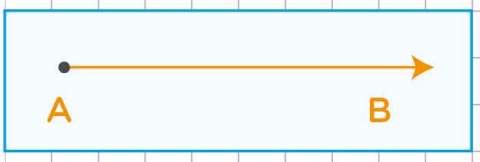

is .....

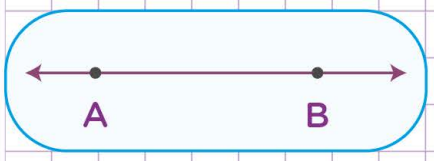

is .....

All rights reserved

Solution

Name: ..... Class: .....

Lines, line segments and rays

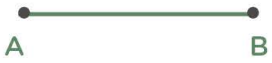

What is the name of this figure?

Line segmet AB.

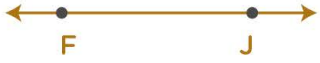

What is the name of this figure?

Line FJ.

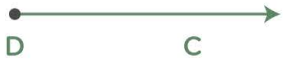

What is the name of this figure?

Ray DC.

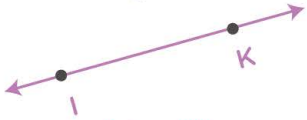

What is the name of this figure?

Line IK.

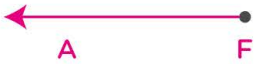

What is the name of this figure?

Ray FA.

Identify which of the figures below is a line, ray or line segment (A,B).

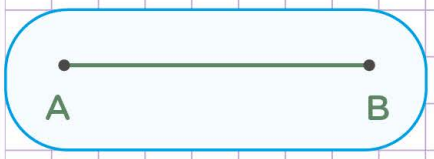

is Line segment AB.

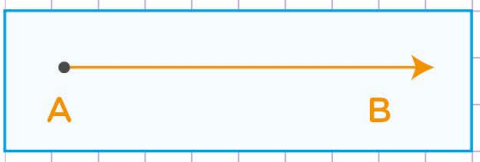

is Ray AB.

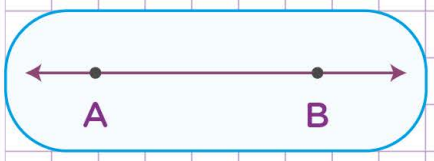

is Line AB.

All rights reserved