Name: ..... Class: .....

What percentage is illustrated?

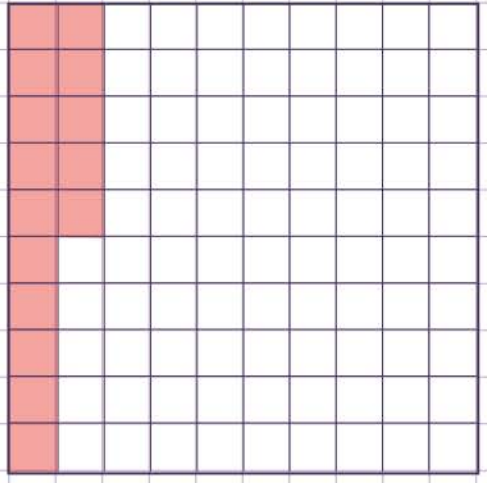

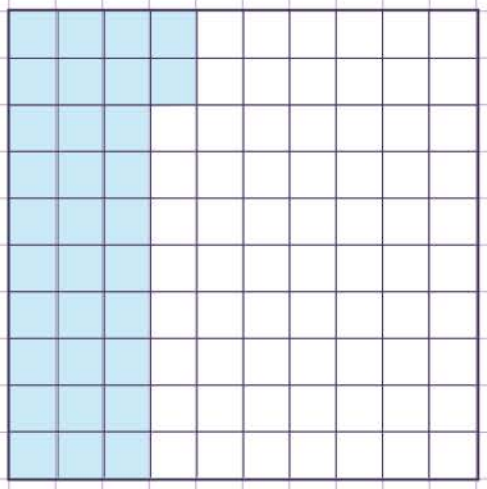

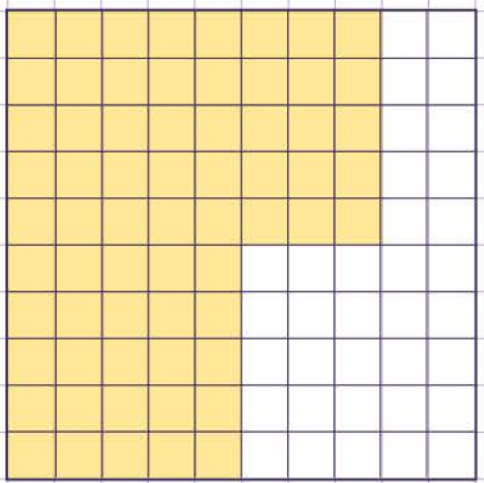

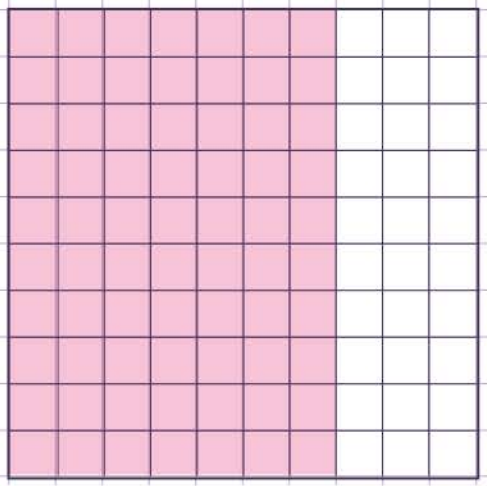

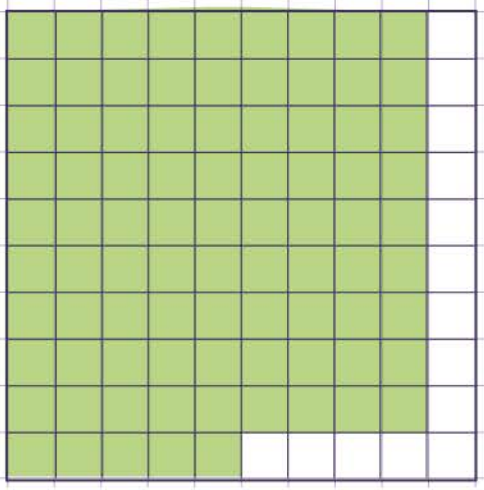

What percentage of the shapes below are shaded?
(Write your answer using a percent sign %).

All rights reserved

Solution

Name: ..... Class: .....

What percentage is illustrated?

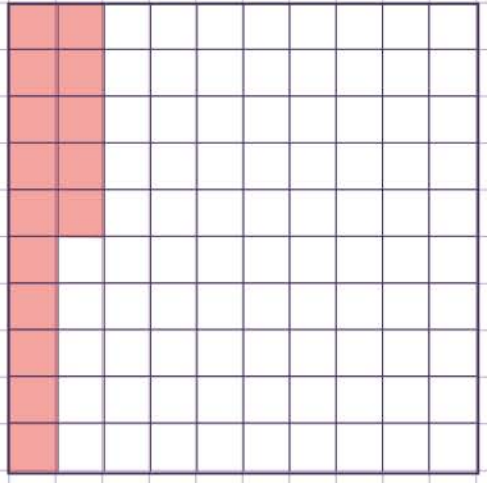

What percentage of the shapes below are shaded?
(Write your answer using a percent sign %).

Count the number of sections = 100 sections.
Count the number of shaded sections = 15 sections.
Now, write 15 of the shaded sections out of 100 sections as a percentage.

= 15%

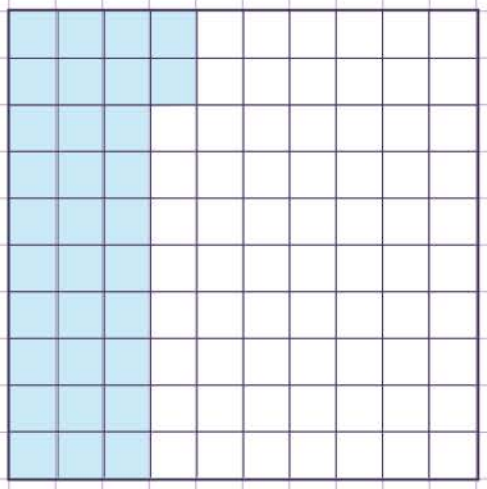

= 32%

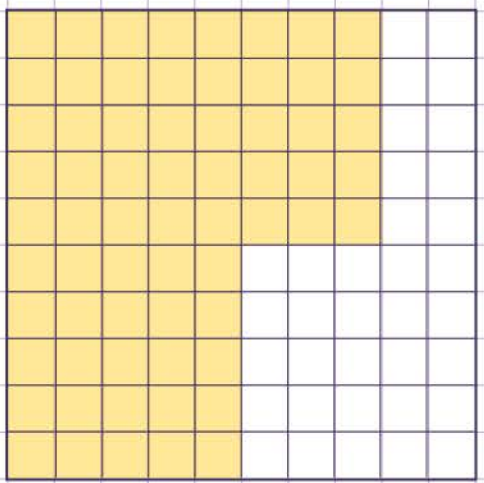

= 65%

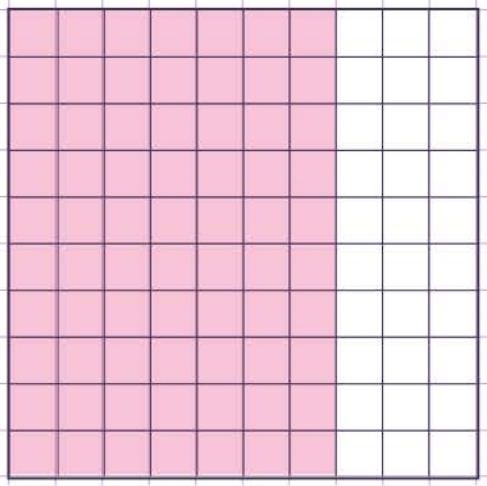

= 70%

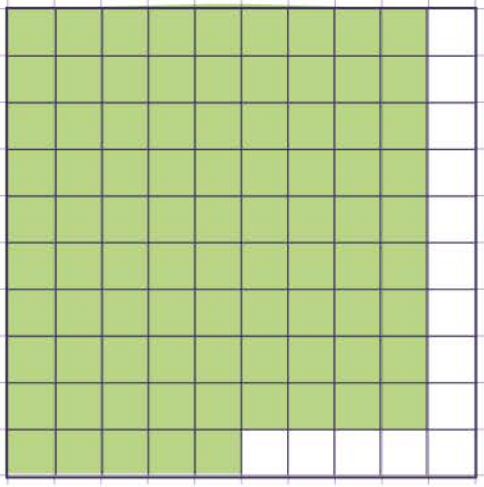

= 86%

All rights reserved